2D Shapes

Color each shapes and Words.

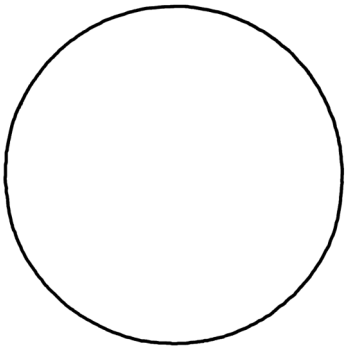

Write the correct number of side and corners of each shapes.

Side _____

Corners _____

Circle

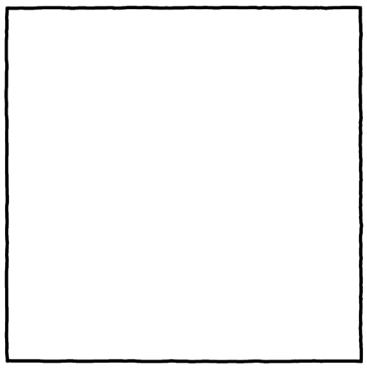

Side _____

Corners _____

Square

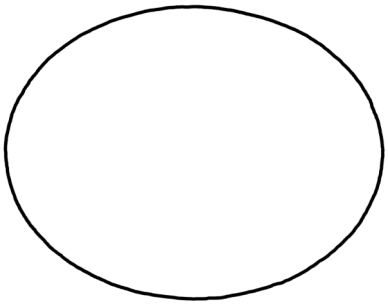

Side _____

Corners _____

Oval

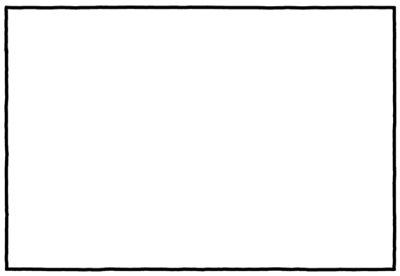

Side _____

Corners _____

Rectangle

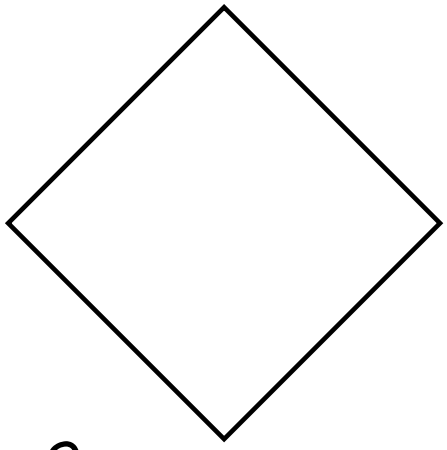

Side _____

Corners _____

Diamond